Course No: CIVL 3311
Course Title: Structural Structure 1
Date: 10/2017
No. of Questions: (3)
Time: 1.00 hours
Using Calculator (Yes)

University of Palestine

First Exam
2017/2018
Total Grade:15

Instructor: Dr. Eng. Mustafa Altayeb
Student No.: _____
Student Name: _____
College Name: _____
Dep. / Specialist: _____
Using Dictionary (Yes)

Question one: 6/2

Classify each of the structures as statically determinate, statically indeterminate, stable, or unstable. If indeterminate, specify the degree of indeterminacy.

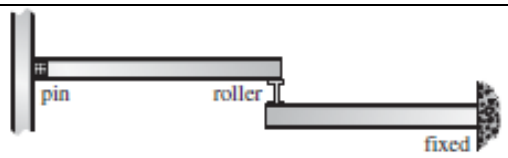 (a)	
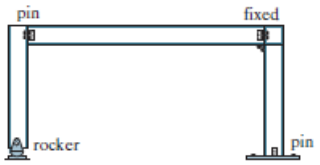	
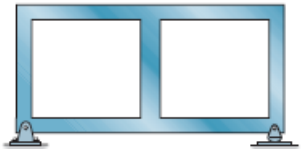	
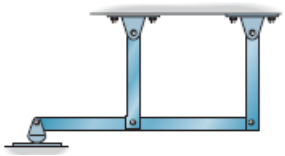	
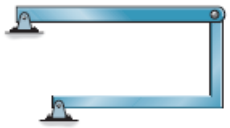	
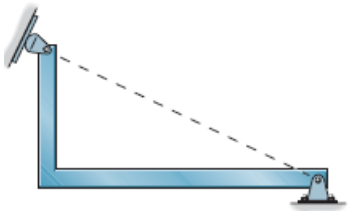	

Course No: CIVL 3311 **Course Title: Structural Structure 1** **Date: 10/2017** **No. of Questions: (3)** **Time: 1.00 hours** **Using Calculator (Yes)**	**University of Palestine** **First Exam** **2017/2018** **Total Grade:15**	**Instructor: Dr. Eng. Mustafa Altayeb** **Student No.: _____** **Student Name: _____** **College Name: _____** **Dep. / Specialist: _____** **Using Dictionary (Yes)**

Question two: 10/2

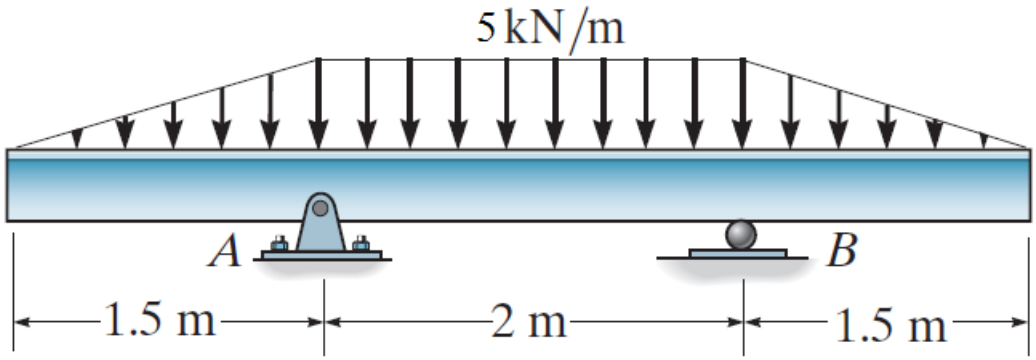

Determine the reactions at the Support **A and B**

University of Palestine

Course No: CIVL 3311		**Instructor: Dr. Eng. Mustafa Altayeb**
Course Title: Structural Structure 1		**Student No.: _____**
Date: 10/2017		**Student Name: _____**
No. of Questions: (3)	**First Exam**	**College Name: _____**
Time: 1.00 hours	**2017/2018**	**Dep. / Specialist: _____**
Using Calculator (Yes)	**Total Grade:15**	**Using Dictionary (Yes)**

Course No: CIVL 3311
Course Title: Structural Structure 1
Date: 10/2017
No. of Questions: (3)
Time: 1.00 hours
Using Calculator (Yes)

University of Palestine

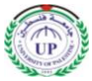

First Exam
2017/2018
Total Grade:15

Instructor: Dr. Eng. Mustafa Altayeb
Student No.: _____
Student Name: _____
College Name: _____
Dep. / Specialist: _____
Using Dictionary (Yes)

Question three: 14/2

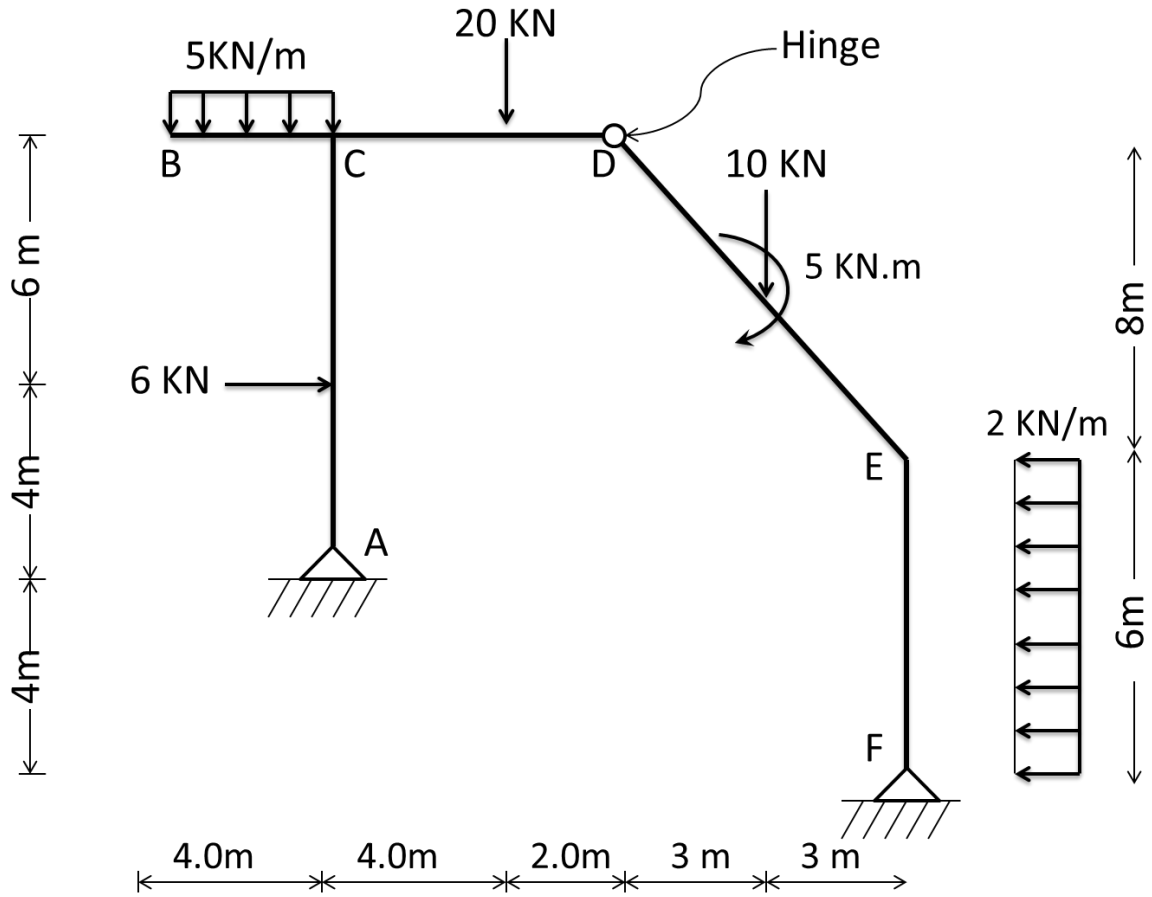

Determine the reactions at the Support **A and F**

University of Palestine

Course No: CIVL 3311
Course Title: Structural Structure 1
Date: 10/2017
No. of Questions: (3)
Time: 1.00 hours
Using Calculator (Yes)

First Exam
2017/2018
Total Grade:15

Instructor: Dr. Eng. Mustafa Altayeb
Student No.: _____
Student Name: _____
College Name: _____
Dep. / Specialist: _____
Using Dictionary (Yes)

Course No: CIVL 3311
Course Title: Structural Structure 1
Date: 10/2017
No. of Questions: (3)
Time: 1.00 hours
Using Calculator (Yes)

University of Palestine

First Exam
2017/2018
Total Grade:15

Instructor: Dr. Eng. Mustafa Altayeb
Student No.: _____
Student Name: _____
College Name: _____
Dep. / Specialist: _____
Using Dictionary (Yes)

End of Questions

Good Luck

University of Palestine

Course No: CIVL 3311
Course Title: Structural Structure 1
Date: 10/2017
No. of Questions: (3)
Time: 1.00 hours
Using Calculator (Yes)

First Exam
2017/2018
Total Grade:15

Instructor: Dr. Eng. Mustafa Altayeb
Student No.: _____
Student Name: _____
College Name: _____
Dep. / Specialist: _____
Using Dictionary (Yes)